Graphing Linear Equations #1

Graph the linear equation

1)

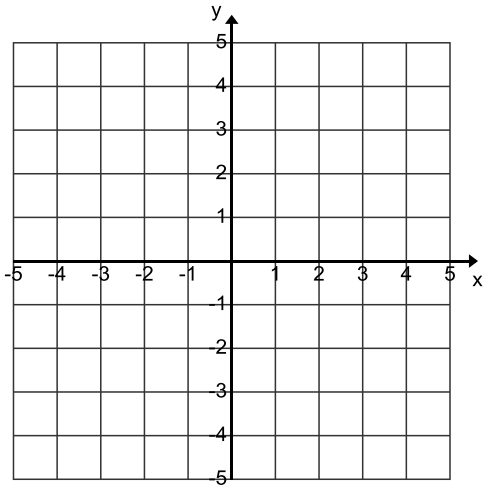

$y = 5x - 3$

2)

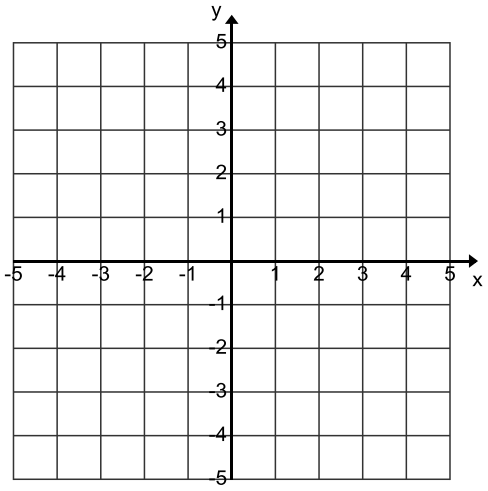

Graphing Linear Equations #1

$y = 4 - \frac{1}{2}x$

3)

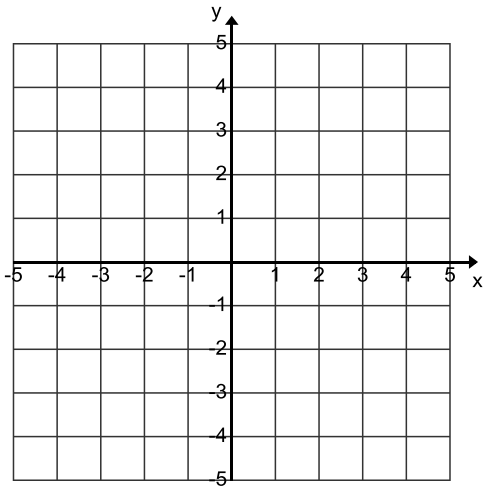

$3x + y = 1$

4)

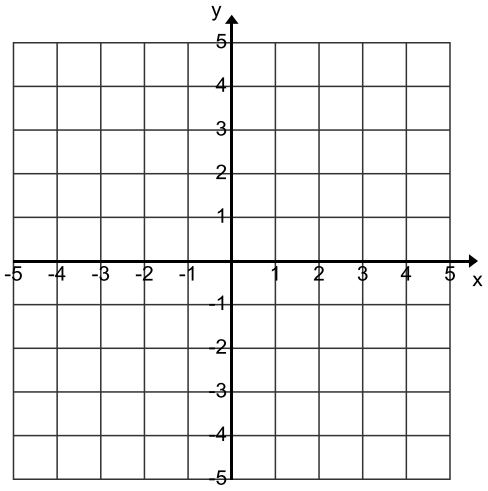

$2x + 5y = 10$