Name _____

Standard Form	Factored Form	x - intercepts	Graph	Solutions
1) $y = x^2 + 4x + 3$			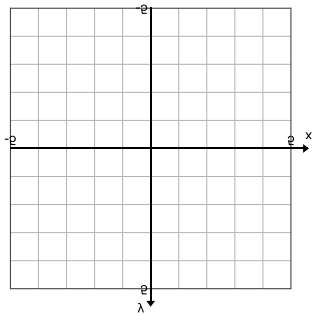	
2)	$y = (x + 5)(x - 1)$		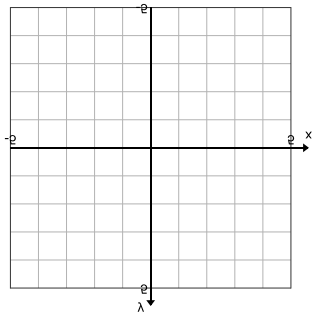	
3) $y = -x^2 + 6x - 5$			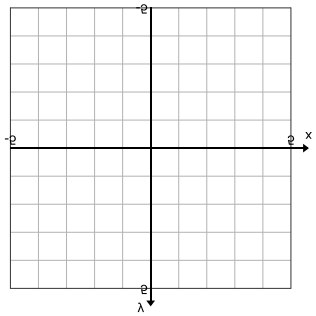	

Name _____

Standard Form	Factored Form	x-intercepts	Graph	Solutions
4) $y = 2x^2 - 8x + 6$			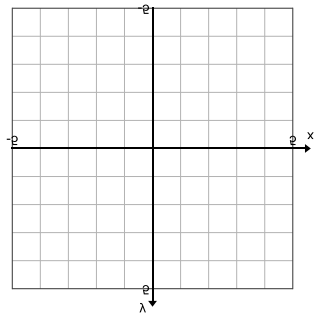	
5)	$y = -(x + 5)(x + 3)$		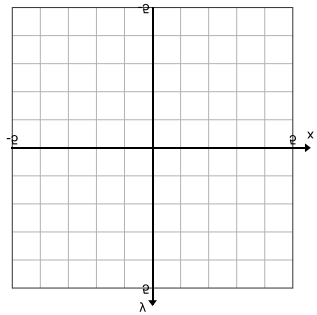	
6)			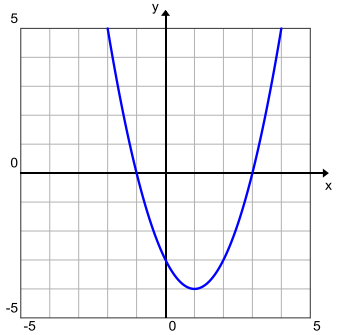	