Homework – Solving Systems by Graphing

Solve by graphing

1)

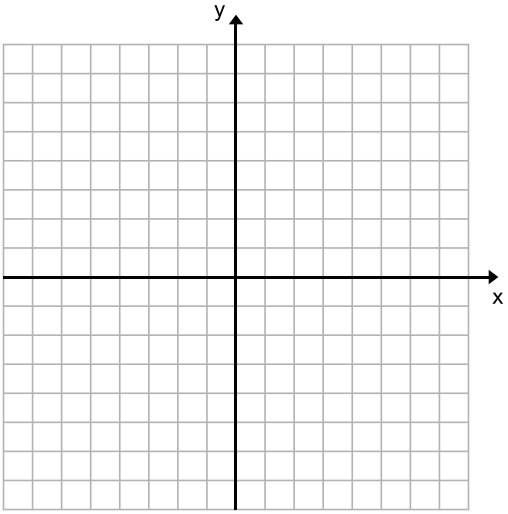

$3x - 2y = 2$
   $x + 2y = 6$

2)

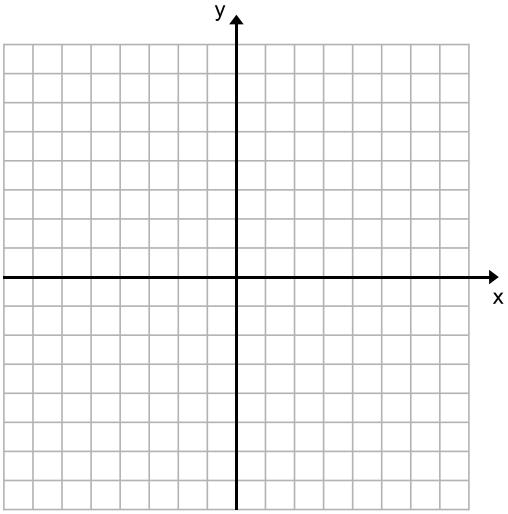

$2x - 3y = 1$
   $x + y = 3$

3)

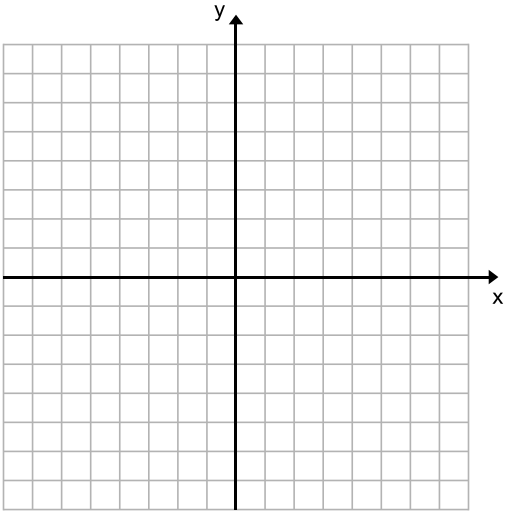

$x - 3y = -5$
   $-2x + 3y = 10$

4)

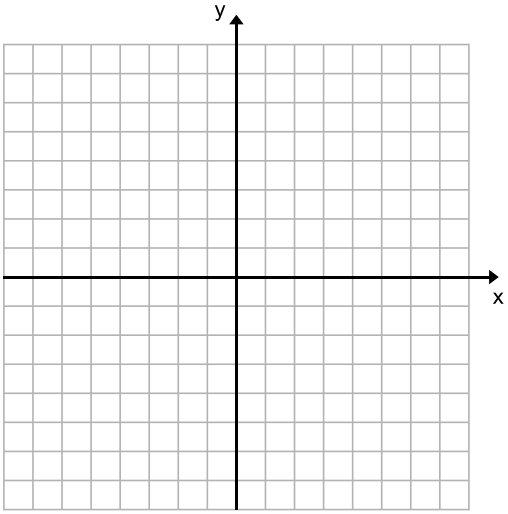

$x - y = -1$
   $-2x + y = -2$